Chapter 1: Counting Numbers Up to 5

i.

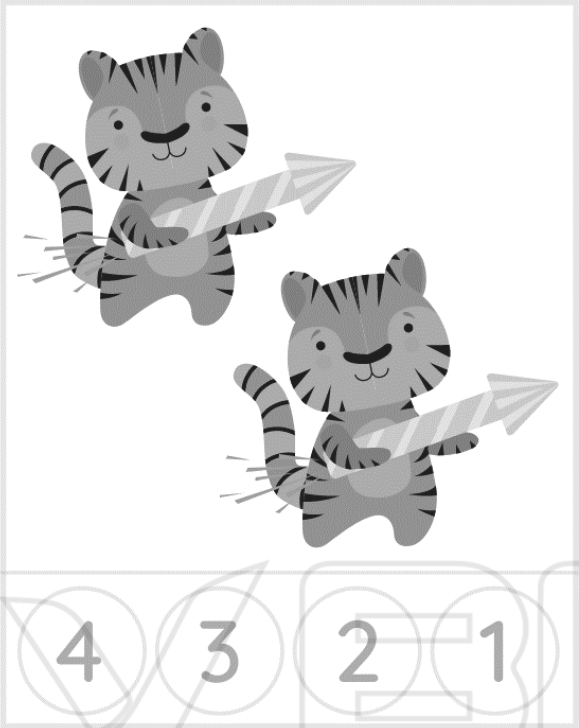

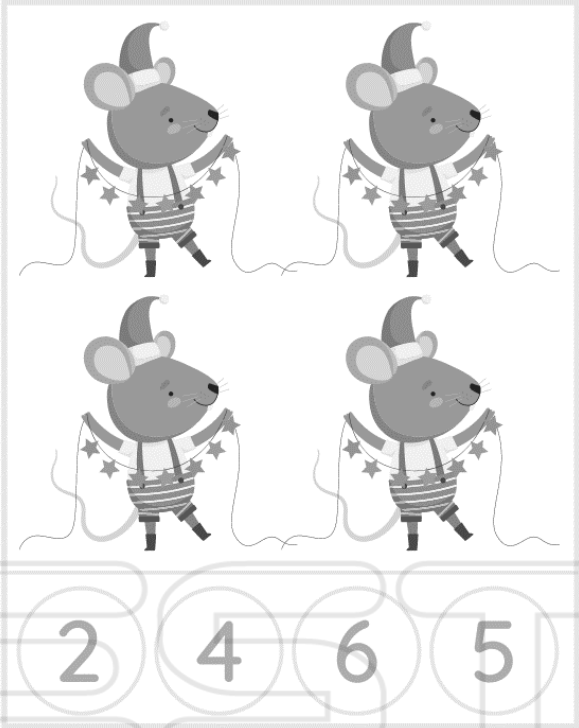

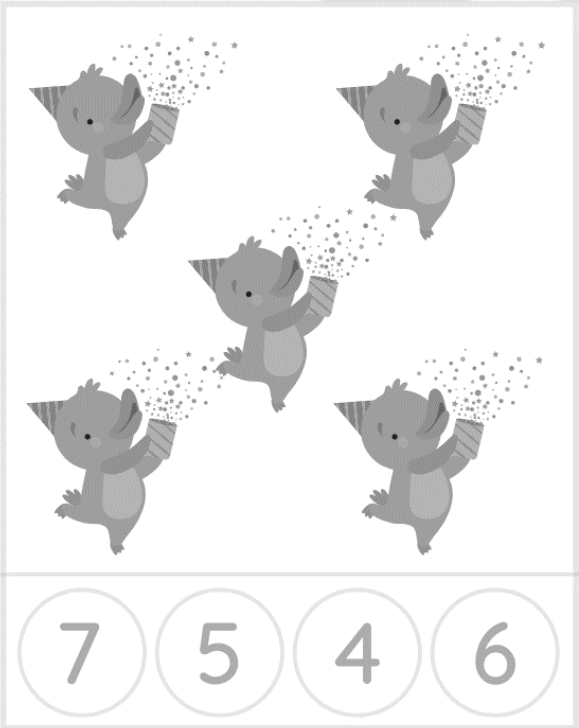

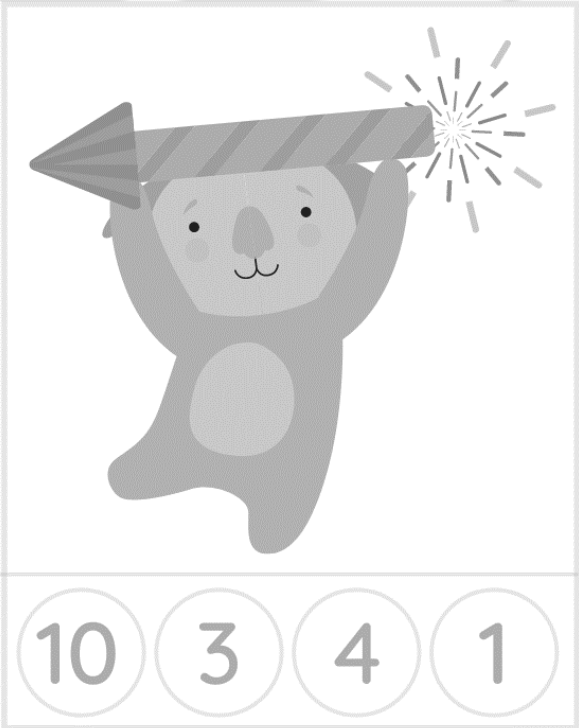

Count the animals in each box and colour the correct number.

ii. Count the animals in each box and colour the correct number.

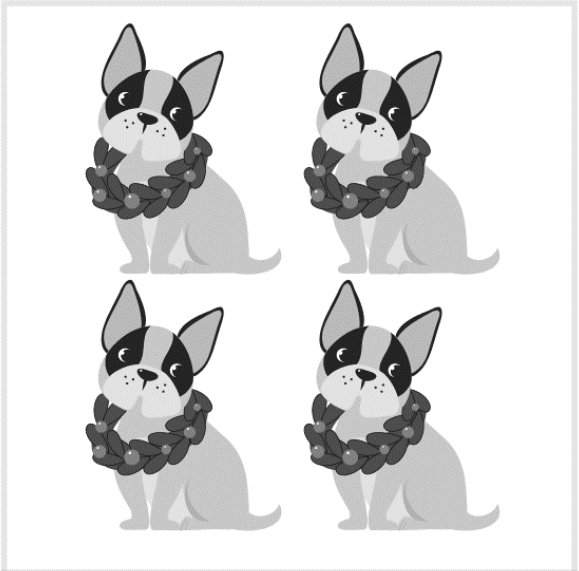

4 3 2 1

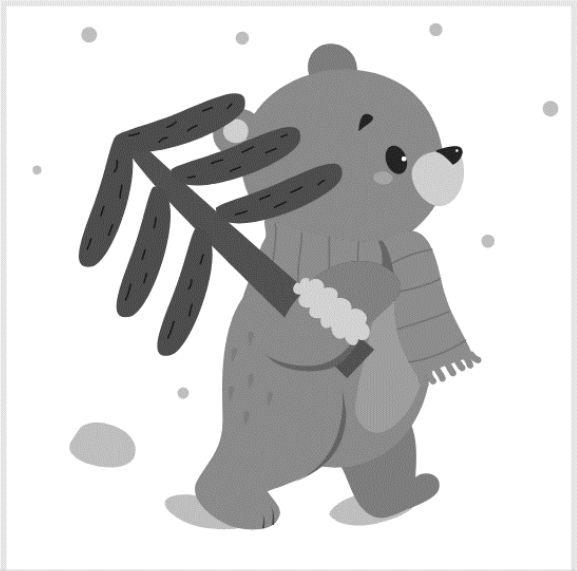

1 3 6 5

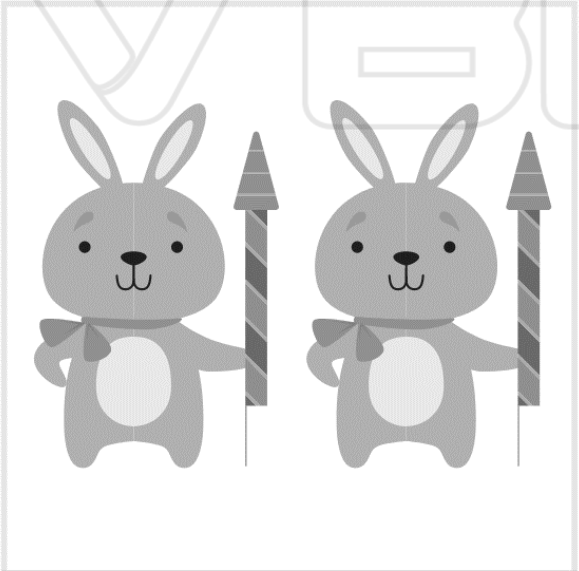

1 4 2 6

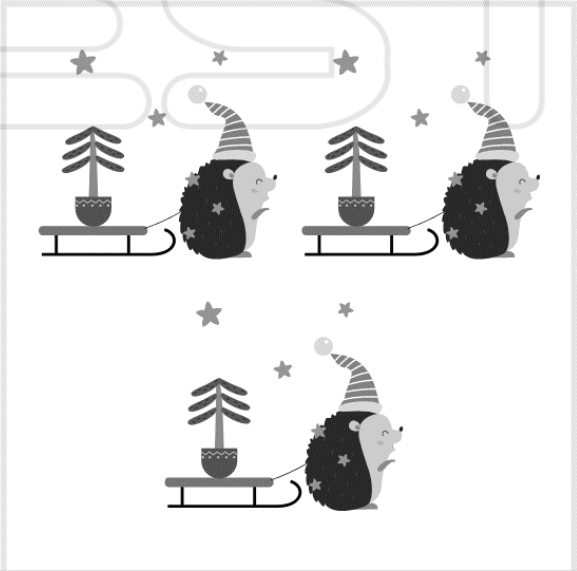

6 3 4 5

iii. Count the animals in each box and colour the correct number.

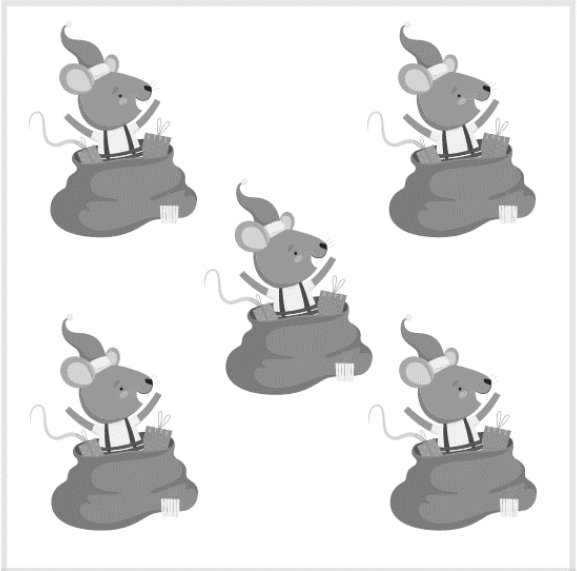

5 6 7 8

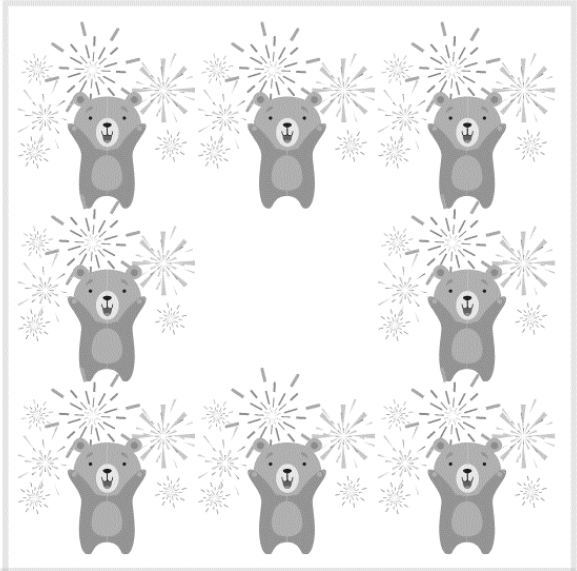

3 8 6 5

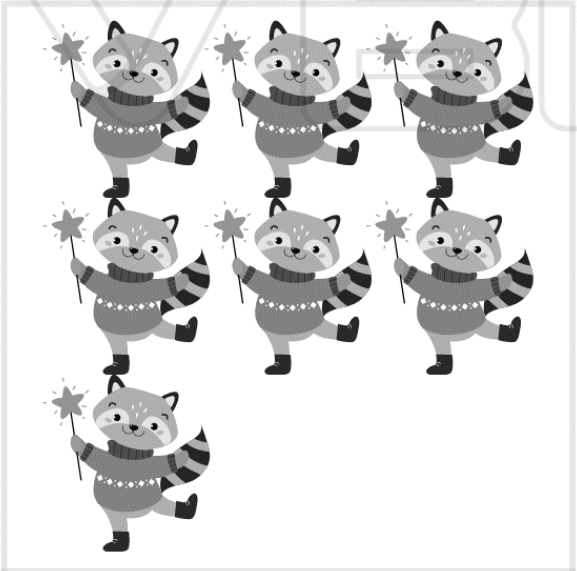

7 8 9 6

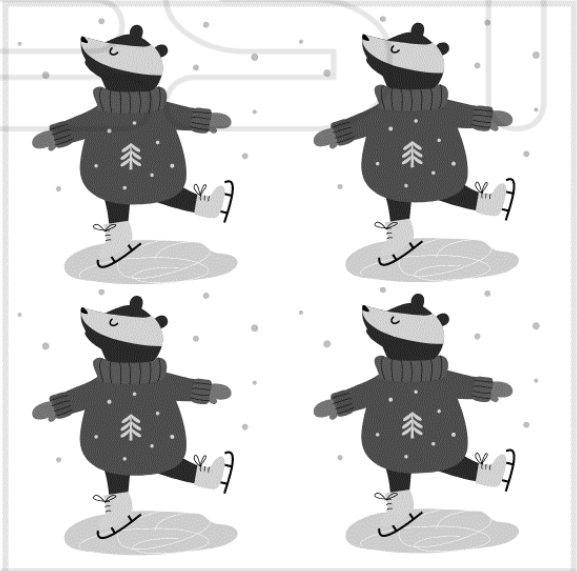

5 4 6 8

iv.

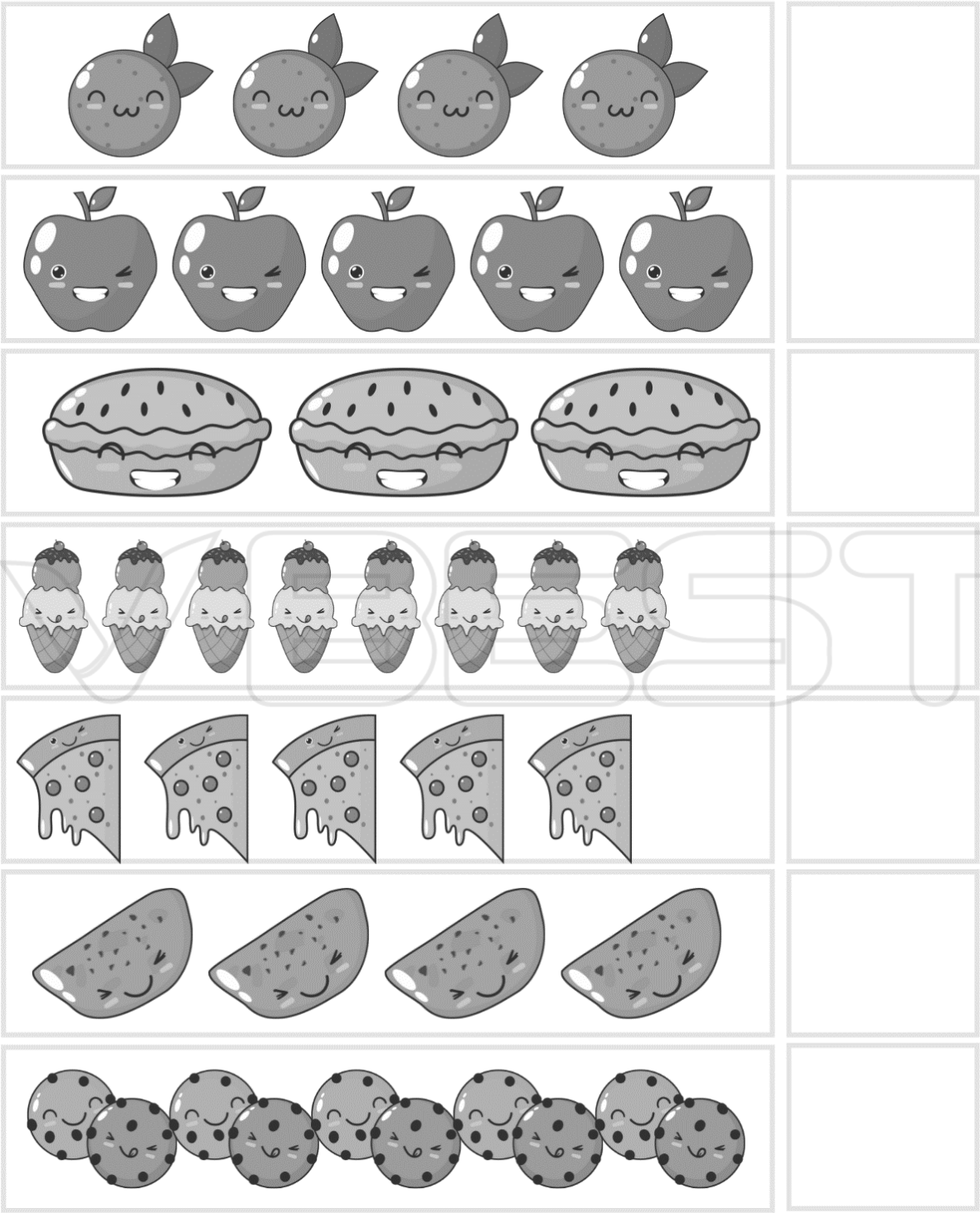

How many food elements do you count?

Write the number in the box next to it.