Chapter 10: Percents

Write the percentage of the image.

1.

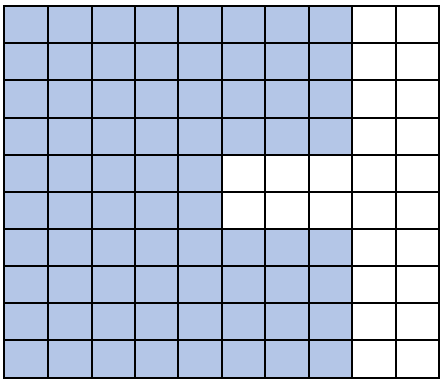

2.

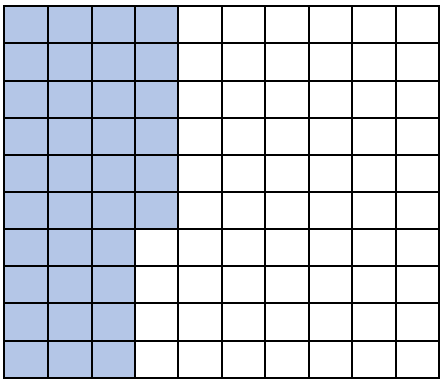

3.

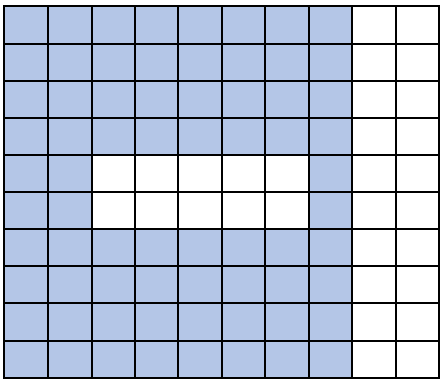

Count.

1. 50% of 300 = _____
2. 34% of 502 = _____
3. 61% of 43 = _____
4. 39% of 79 = _____
5. 77% of 4 = _____
6. 90% of 421 = _____
7. 54% of 99 = _____
8. 74% of 45 = _____
9. 84% of 29 = _____
10. 93% of 83 = _____
11. 49% of 384 = _____
12. 48% of 538 = _____
13. 29% of 284 = _____
14. 77% of 63 = _____
15. 94% of 90 = _____
16. 30% of 38 = _____
17. 99% of 25 = _____
18. 89% of 49 = _____
19. 75% of 96 = _____
20. 87% of 46 = _____

Read and solve.

1. Jia Jia has 240 marbles. She gives 30% of glass marbles to Xiao Yu. How many marbles Xiao Yu will get?

2. Si Min plans to save RM1,500 in a year, she achieved 85% now. How much does Si Min have now?

3. Jason is 182cm tall. If Jane's height is 90% of Jason's height, how tall is Jane?

4. Lala Café's profit in 2015 was RM23,800. The profitability of cafe increased by 12% in 2016 compared to 2015. What was the cafe's profitability in 2016?

5. Jiamin got a 30% discount on the European tour package at the travel market, which was originally priced at RM 8 650. How much money did Jiamin manage to save?

6. The box contains 800 ballpoint pens. Blue ballpoint pens account for 35% of the total, with black and red ballpoint pens accounting for the remainder. The number of black ballpoint pens and red ballpoint pens were the same after Qiao Er withdrew 20 black ballpoint pens from the box. What is the total number of black ballpoint pens in the box?