



Chapter 1: Counting Numbers Up to 5

i. Count the animals in each box and colour the correct number.



Two tigers are shown, each holding a rocket. Below the box are four circles containing the numbers 4, 3, 2, and 1. The number 3 is circled in red.



Four mice are shown, each juggling three balls. Below the box are four circles containing the numbers 2, 4, 6, and 5. The number 4 is circled in red.




Five bats are shown, each holding a small firework. Below the box are four circles containing the numbers 7, 5, 4, and 6. The number 5 is circled in red.



A bear is shown holding a large firework that is exploding. Below the box are four circles containing the numbers 10, 3, 4, and 1. The number 3 is circled in red.


ii. Count the animals in each box and colour the correct number.



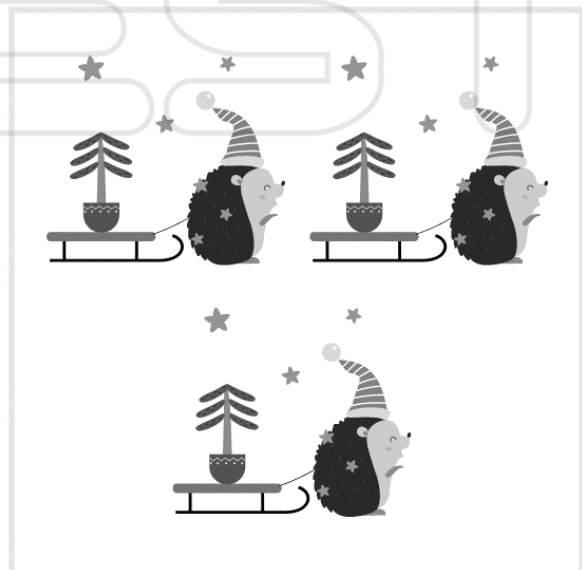
4 3 2 1



1 3 6 5




1 4 2 6




6 3 4 5


iii. Count the animals in each box and colour the correct number.




5 6 7 8



3 8 6 5



7 8 9 6



5 4 6 8

iv. How many food elements do you count?

Write the number in the box next to it.

